Name: _____ Date: _____

# Telling the Time – O' Clock

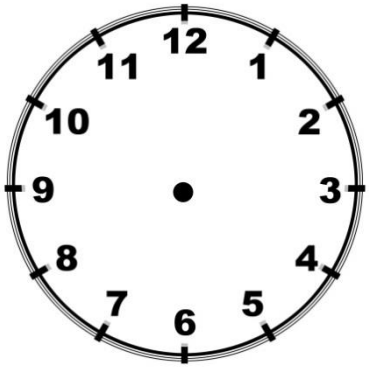

**Show the time by drawing the hour hand and minute hands on the clock faces.**

5:00

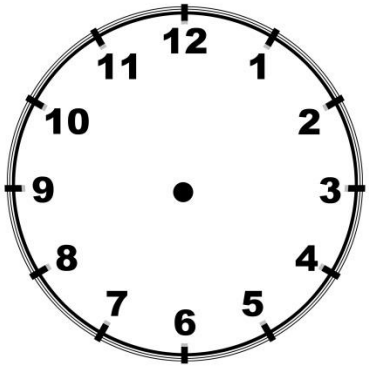

11 o' clock

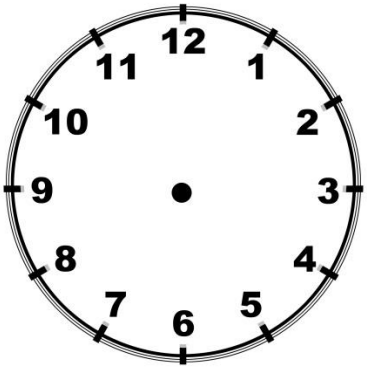

8 o' clock

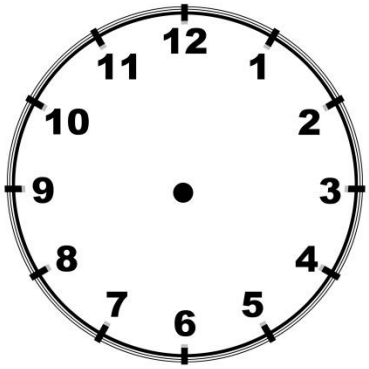

6:00

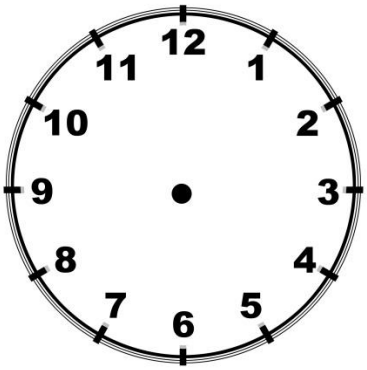

1:00

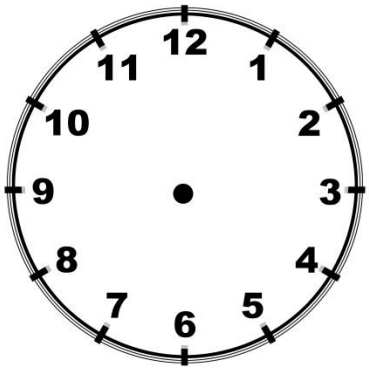

12 o' clock

Visit https://worksheetswithfun.com/ for free printable worksheets.
Visit https://educationwithfun.com/ for study material.

# Telling the Time – O' Clock

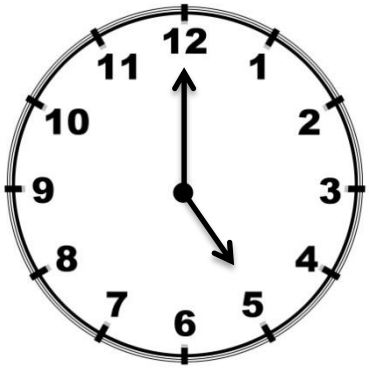

**Show the time by drawing the hour hand and minute hands on the clock faces.**

5:00

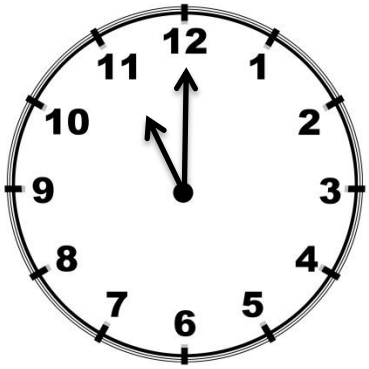

11 o' clock

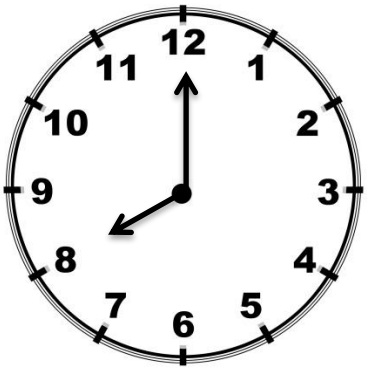

8 o' clock

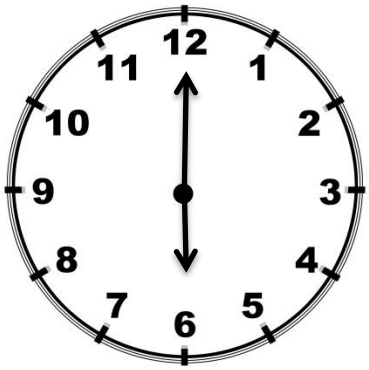

6:00

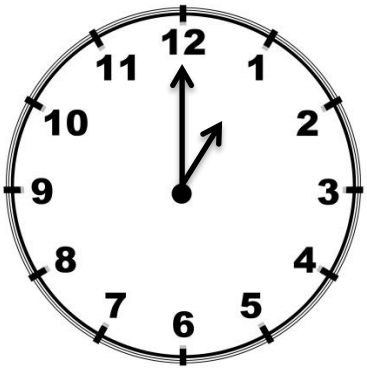

1:00

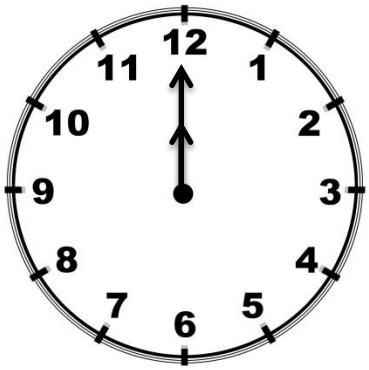

12 o' clock

https://worksheetswithfun.com/