Name: _____ Date: _____

Telling the Time – O' Clock

Show the time by drawing the hour hand and minute hands on the clock faces.

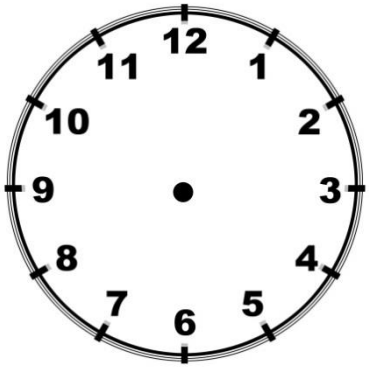

4 o' clock

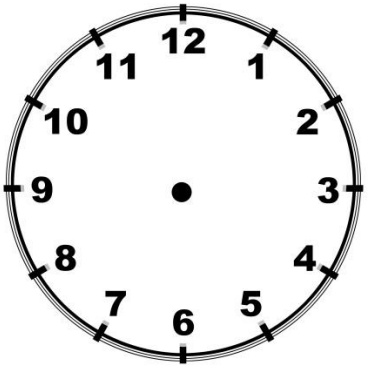

7 o' clock

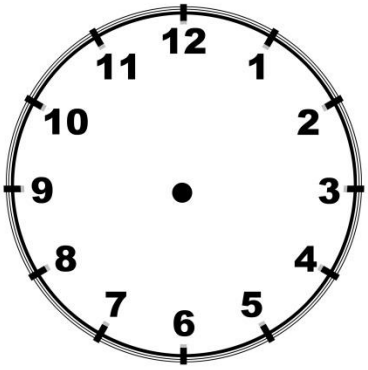

9:00

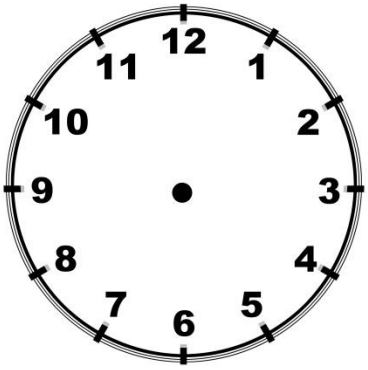

3:00

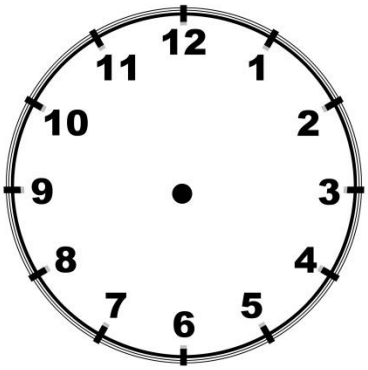

2 o' clock

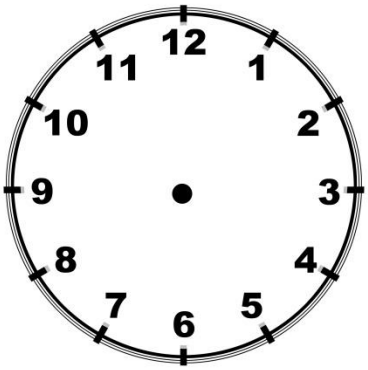

10:00

https://worksheetswithfun.com/

Telling the Time – O' Clock

Show the time by drawing the hour hand and minute hands on the clock faces.

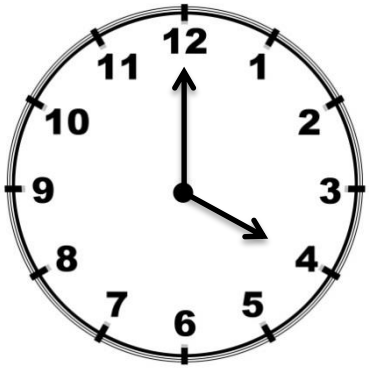

4 o' clock

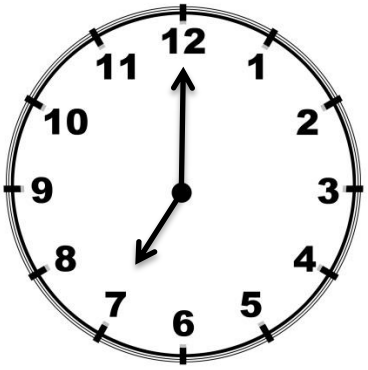

7 o' clock

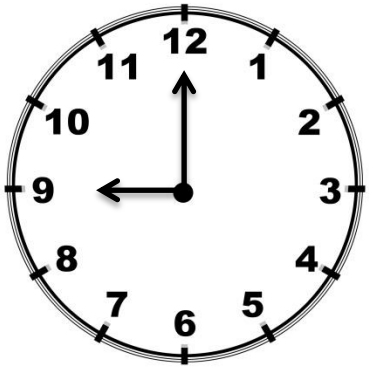

9:00

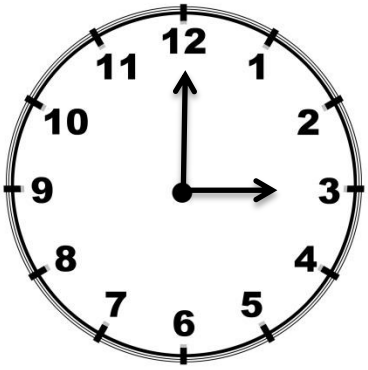

3:00

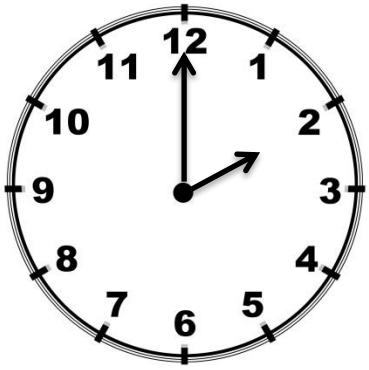

2 o' clock

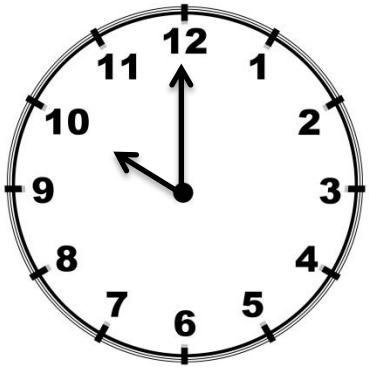

10:00

https://worksheetswithfun.com/