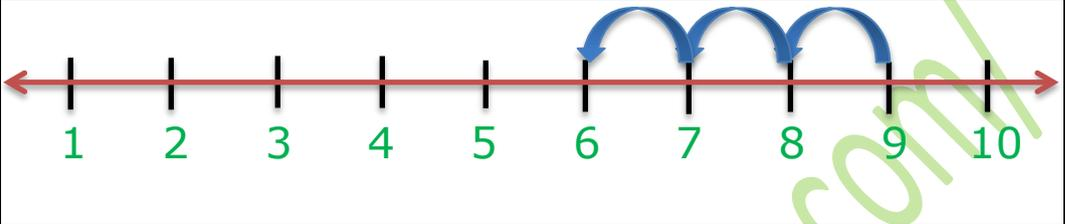
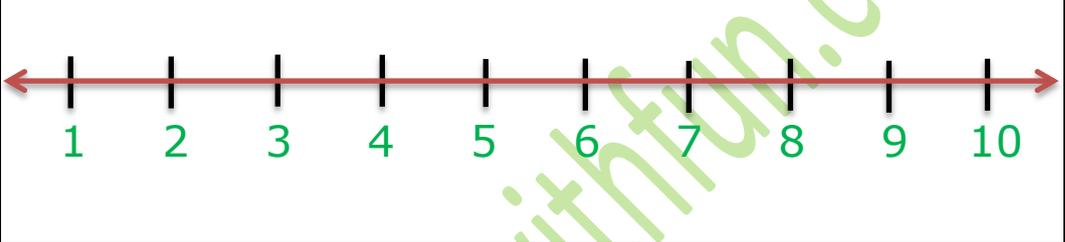
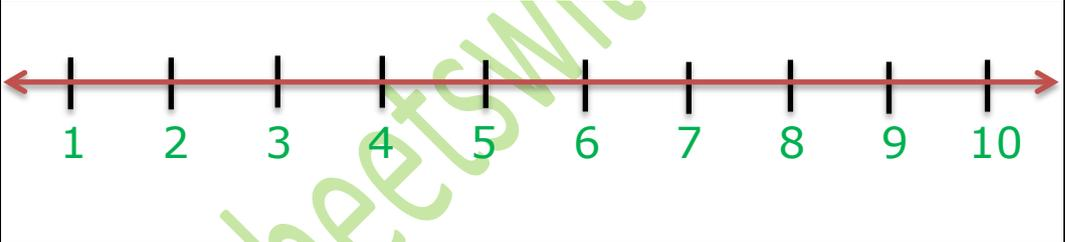
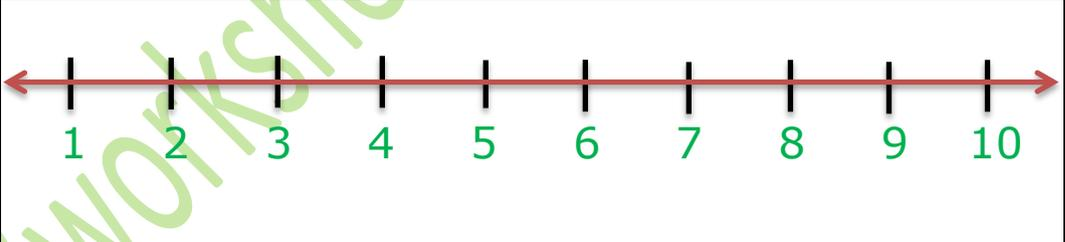
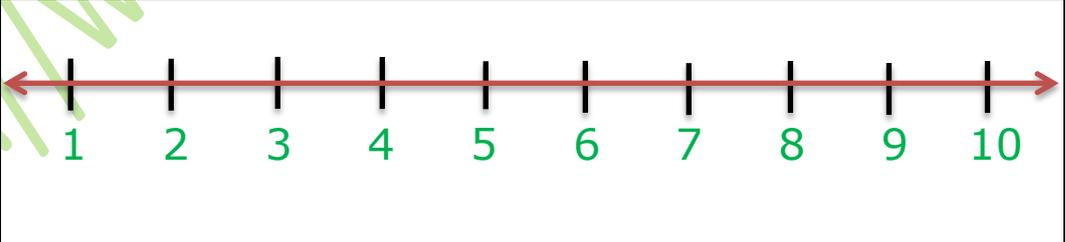
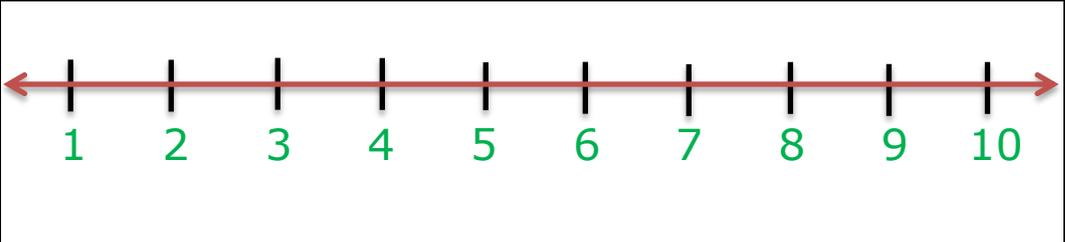
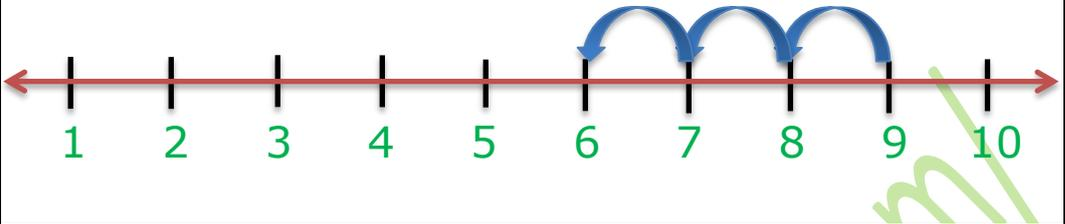
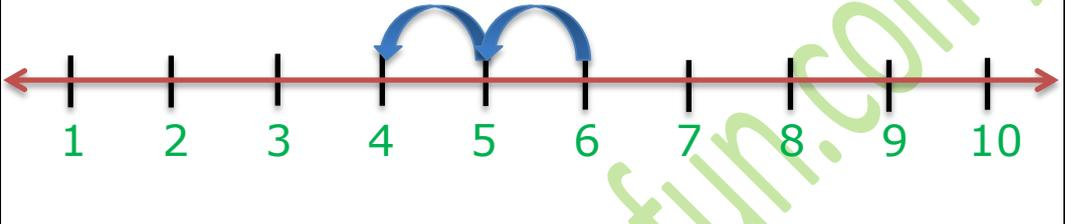
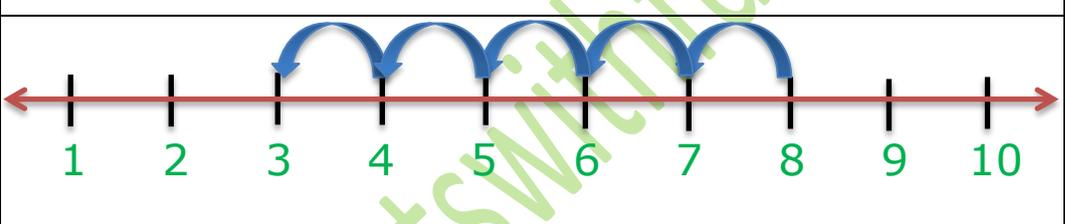
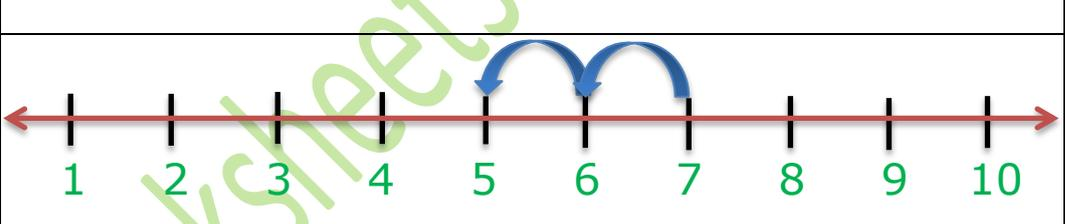
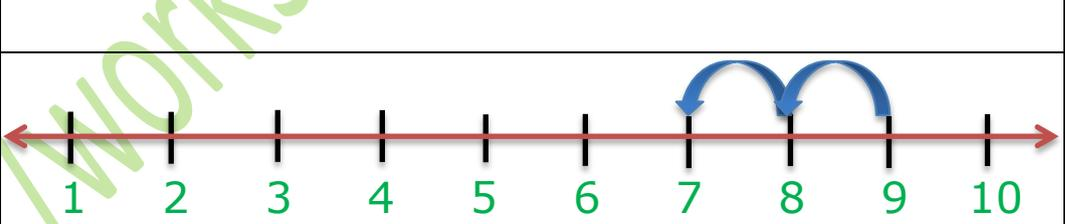
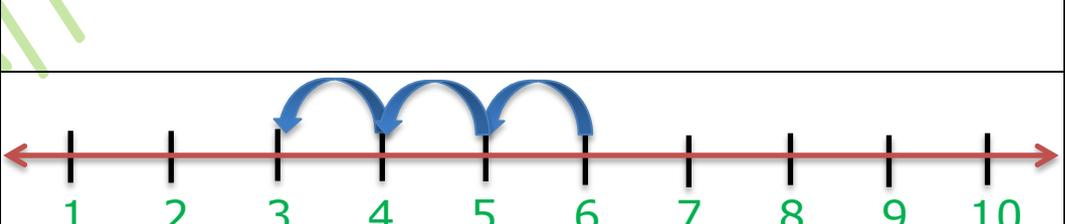


Name: _____ Date: _____

Subtraction on Number Line

$9 - 3 = 6$	
$6 - 2 = \underline{\quad}$	
$8 - 5 = \underline{\quad}$	
$7 - 2 = \underline{\quad}$	
$9 - 2 = \underline{\quad}$	
$6 - 3 = \underline{\quad}$	

Subtraction on Number Line

$9 - 3 = 6$	 A number line from 1 to 10. Three blue curved arrows point left from 9 to 8, 8 to 7, and 7 to 6. The numbers 1 through 10 are written below the line.
$6 - 2 = 4$	 A number line from 1 to 10. Two blue curved arrows point left from 6 to 5, and 5 to 4. The numbers 1 through 10 are written below the line.
$8 - 5 = 3$	 A number line from 1 to 10. Five blue curved arrows point left from 8 to 7, 7 to 6, 6 to 5, 5 to 4, and 4 to 3. The numbers 1 through 10 are written below the line.
$7 - 2 = 5$	 A number line from 1 to 10. Two blue curved arrows point left from 7 to 6, and 6 to 5. The numbers 1 through 10 are written below the line.
$9 - 2 = 7$	 A number line from 1 to 10. Two blue curved arrows point left from 9 to 8, and 8 to 7. The numbers 1 through 10 are written below the line.
$6 - 3 = 3$	 A number line from 1 to 10. Three blue curved arrows point left from 6 to 5, 5 to 4, and 4 to 3. The numbers 1 through 10 are written below the line.