Name: _____ Date: _____

Subtraction by Backward Counting

15 - 5 = 10	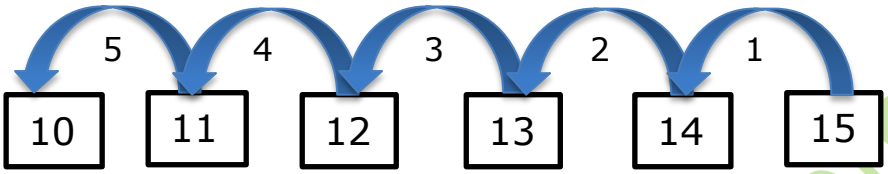
11 - 4 = __	
16 - 6 = __	
8 - 5 = __	
12 - 3 = __	
7 - 6 = __	
9 - 2 = __	

https://worksheetswithfun.com/

Subtraction by Backward Counting

15 - 5 = 10	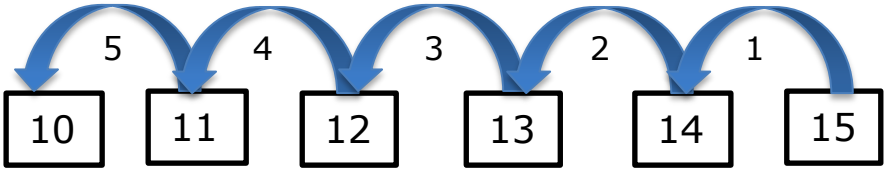
11 - 4 = 7	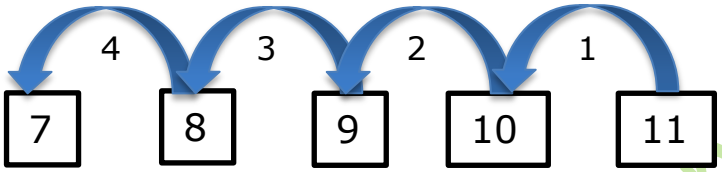
16 - 6 = 10	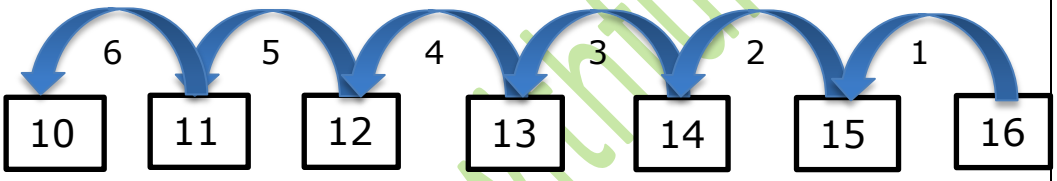
8 - 5 = 3	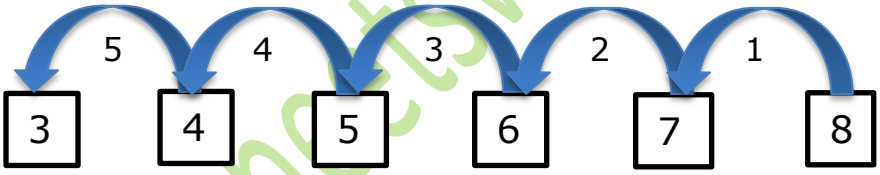
12 - 3 = 9	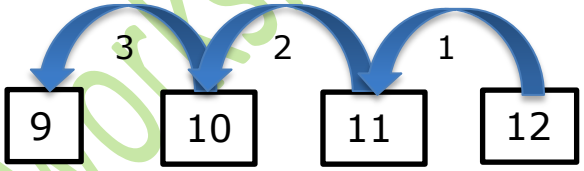
7 - 6 = 1	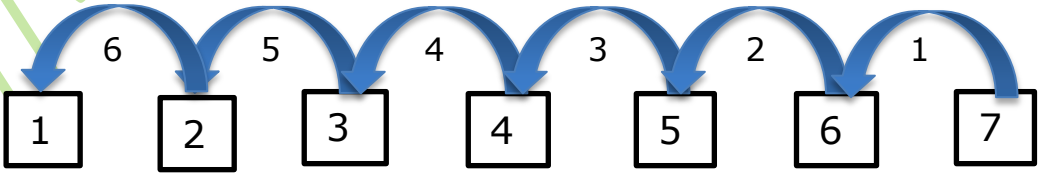
9 - 2 = 7	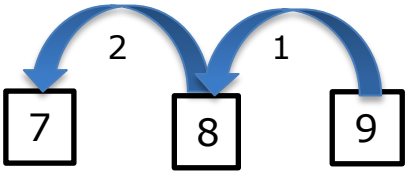

https://worksheetswithfun.com/