Name: _____ Date: _____

## Subtraction by Backward Counting

| | |
|---|---|
| 16 - 5 = 11 | 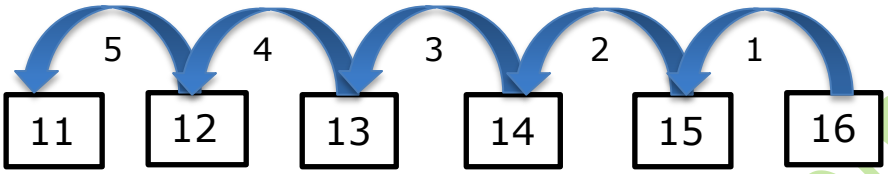  |
| 12 - 4 = ___ | |
| 17 - 6 = ___ | |
| 9 - 5 = ___ | |
| 13 - 3 = ___ | |
| 8 - 6 = ___ | |
| 10 - 2 = ___ | |

https://worksheetswithfun.com/

# Subtraction by Backward Counting

| | |
|---|---|
| 16 - 5 = 11 | 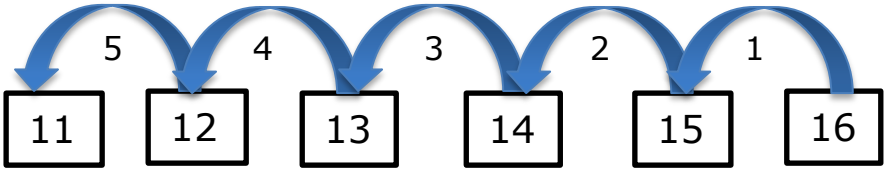  |
| 12 - 4 = 8 | 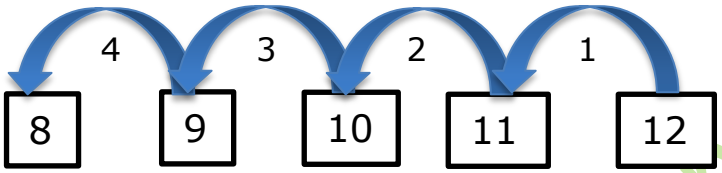  |
| 17 - 6 = 11 | 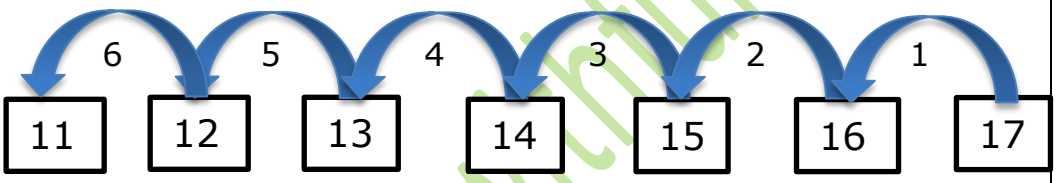  |
| 9 - 5 = 4 | 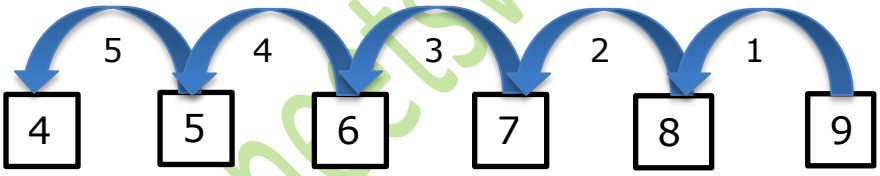  |
| 13 - 3 = 10 | 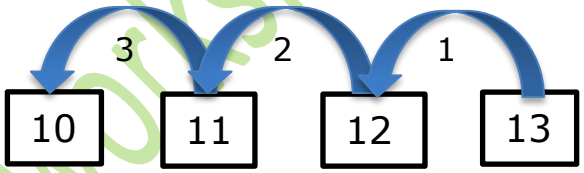  |
| 8 - 6 = 2 | 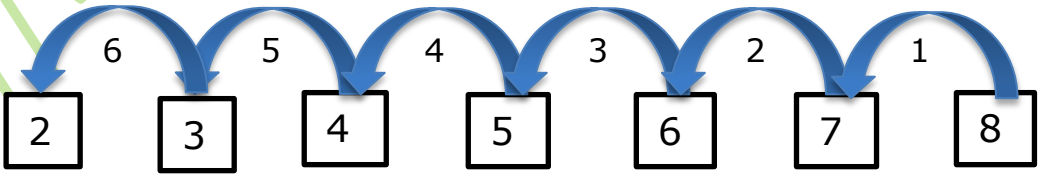  |
| 10 - 2 = 8 | 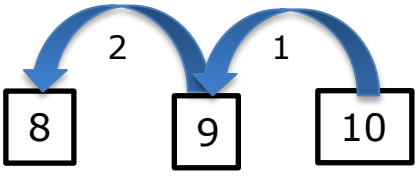  |

https://worksheetswithfun.com/