Name: _____ Date: _____

Subtraction by Backward Counting

11 - 5 = 6	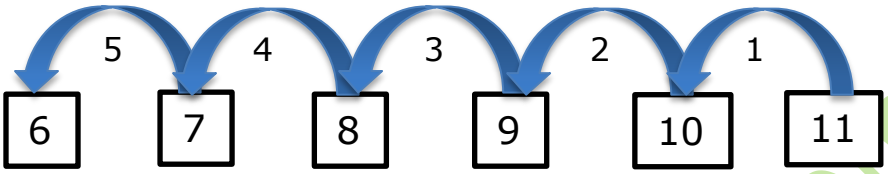
9 - 4 = __	
18 - 6 = __	
8 - 5 = __	
14 - 3 = __	
7 - 6 = __	
11 - 2 = __	

https://worksheetswithfun.com/

Subtraction by Backward Counting

11 - 5 = 6	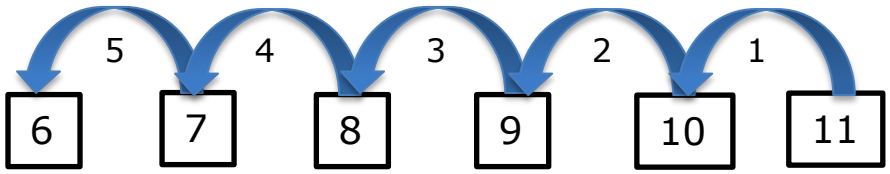
9 - 4 = 5	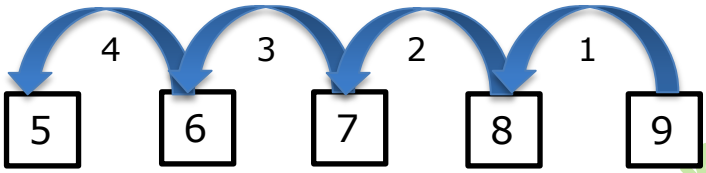
18 - 6 = 12	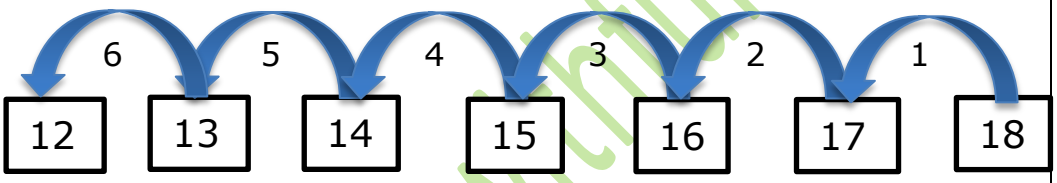
8 - 5 = 3	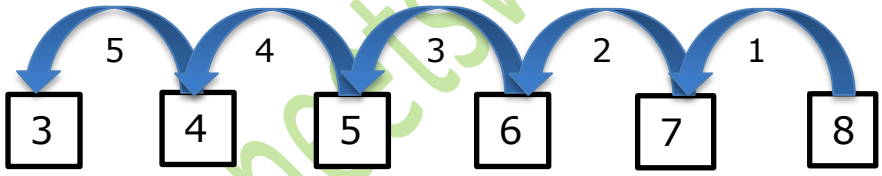
14 - 3 = 11	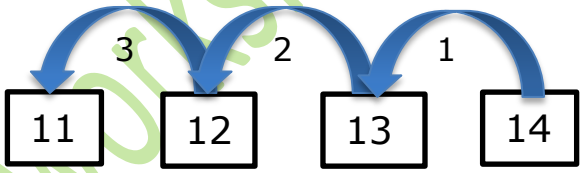
7 - 6 = 1	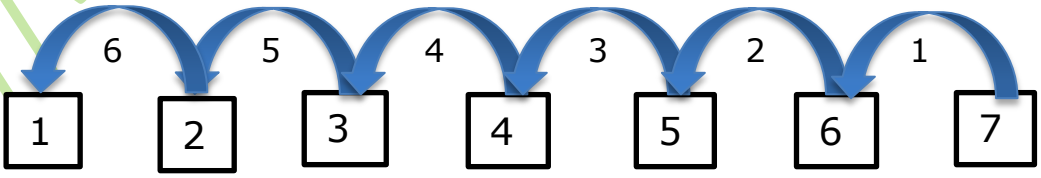
11 - 2 = 9	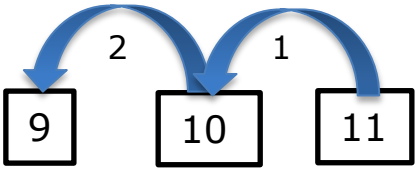

https://worksheetswithfun.com/