Name: _____ Date: _____

Subtraction

How many are left?

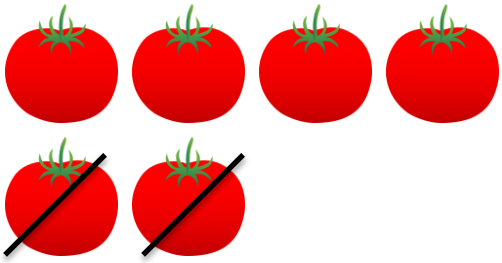	_____ - _____ = _____
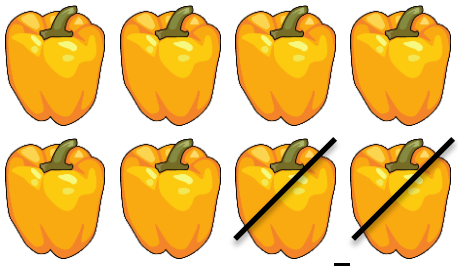	_____ - _____ = _____
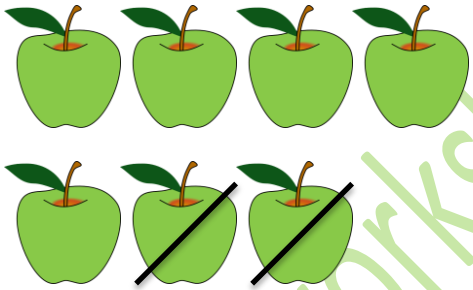	_____ - _____ = _____
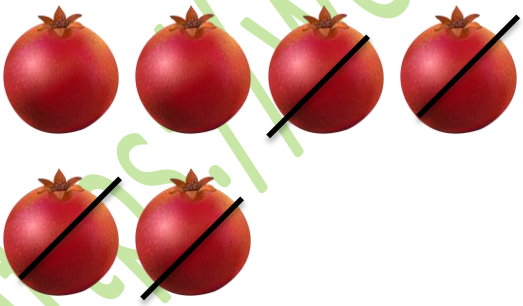	_____ - _____ = _____
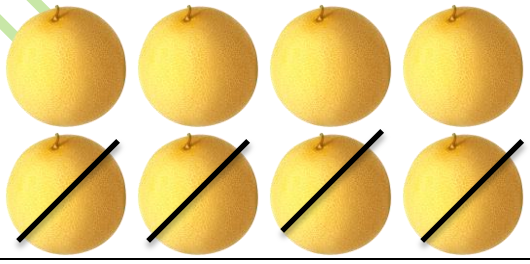	_____ - _____ = _____

https://worksheetswithfun.com/

Subtraction

How many are left?

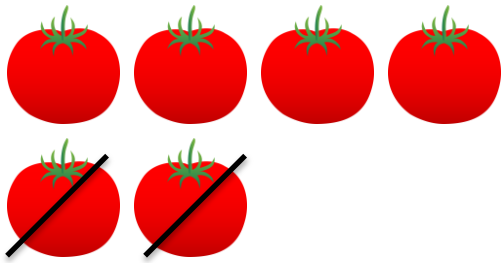	6 - 2 = 4
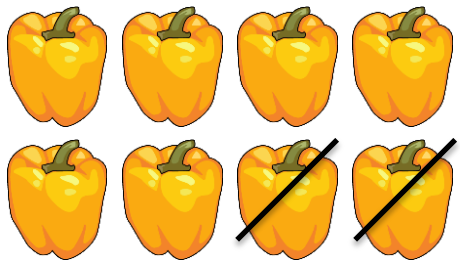	8 - 2 = 6
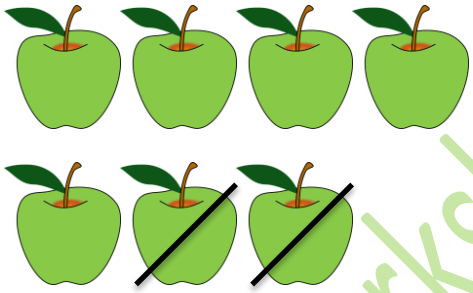	7 - 2 = 5
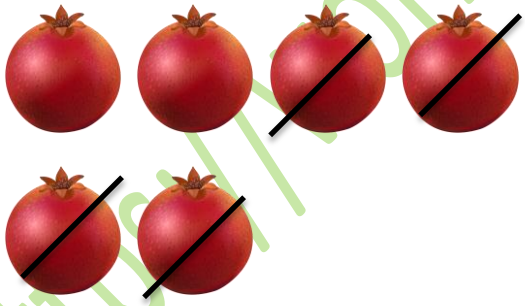	6 - 4 = 2
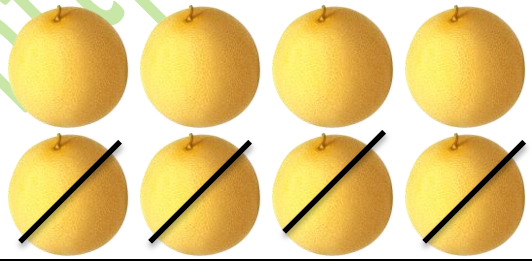	8 - 4 = 4

https://worksheetswithfun.com/