Addition Using Shapes

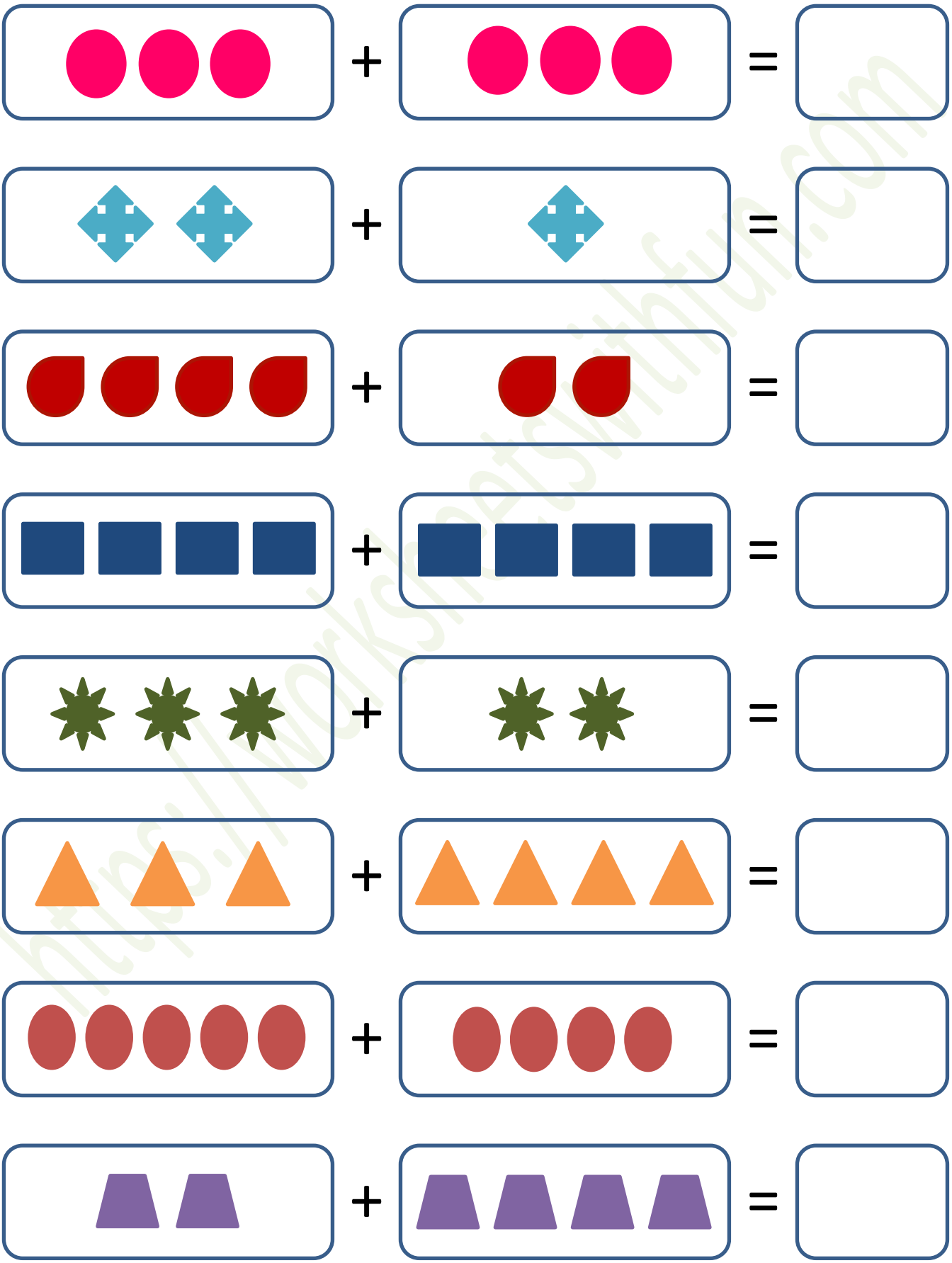

Instructions: Count, sum and write the correct answer in the box.

https://worksheetswithfun.com